Christmas Themed Maths Activity Book

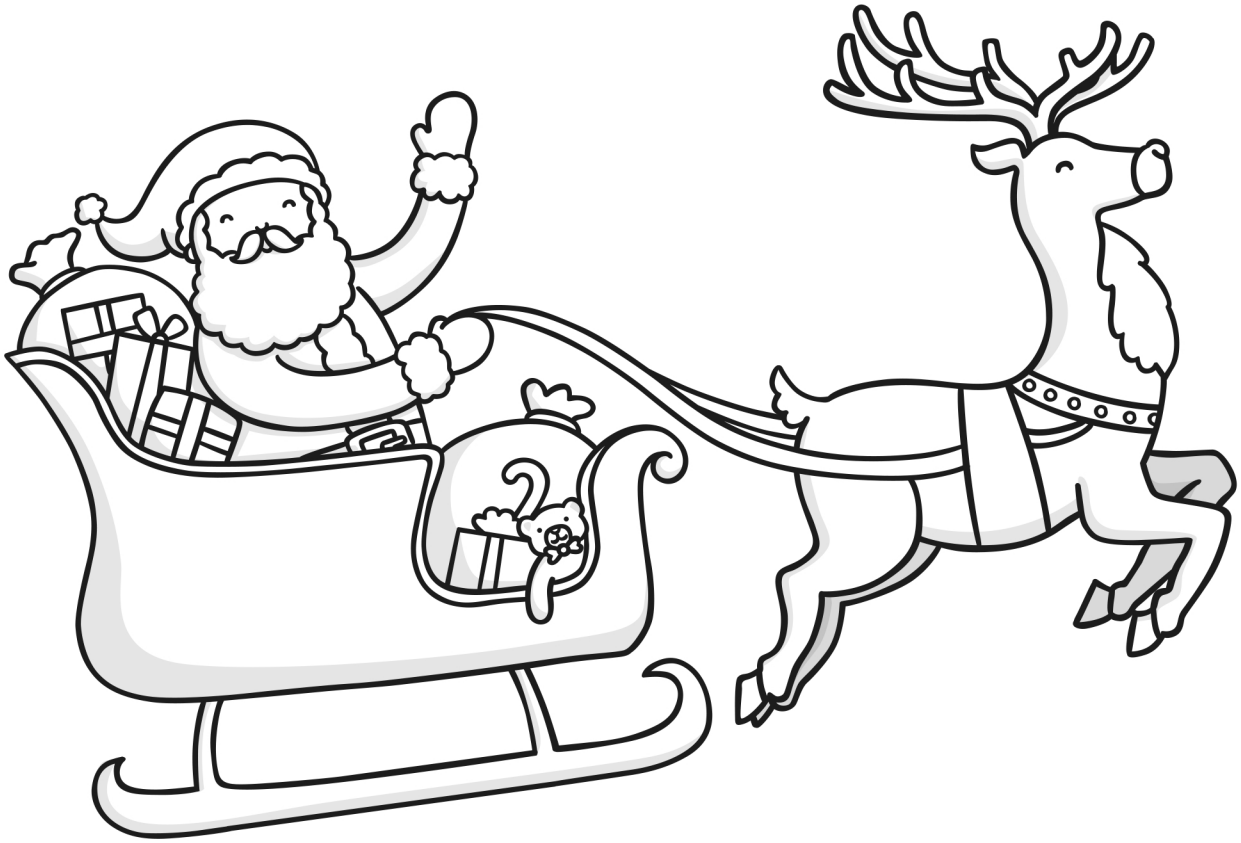

My name is _____

Size Matching Activity

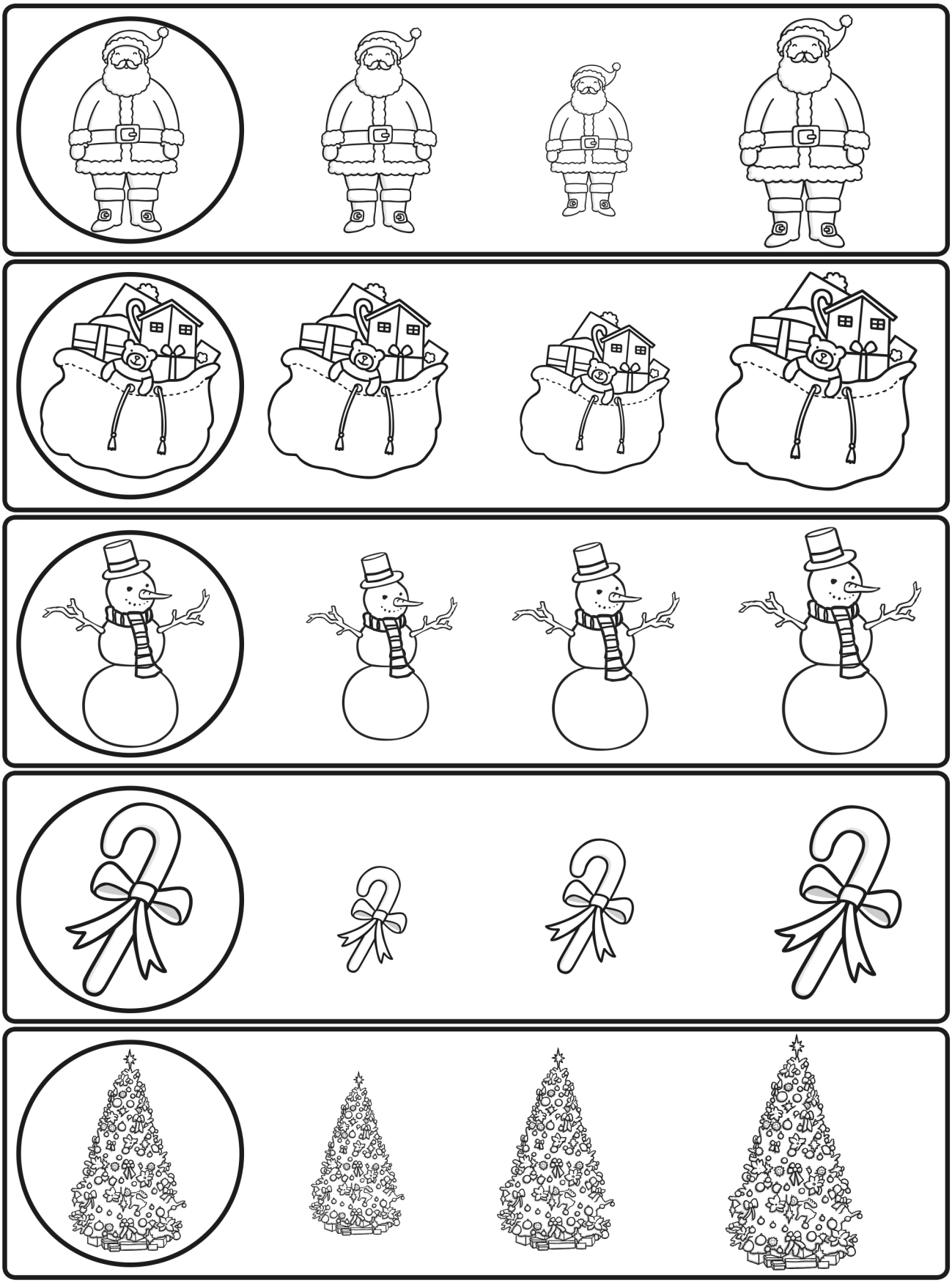

Circle the picture that is the same size as the first picture.

Roll and Colour!

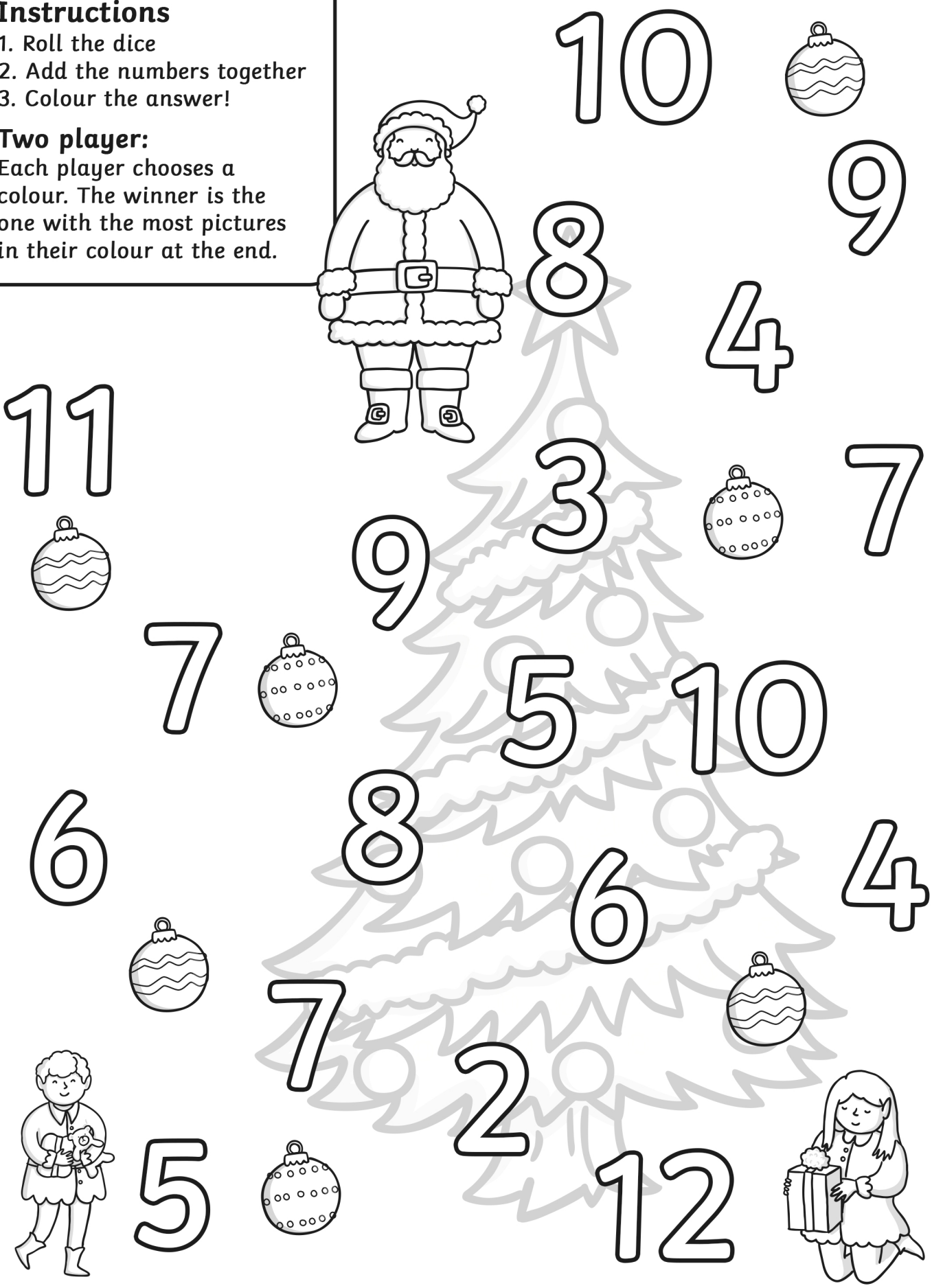

Instructions

1. Roll the dice
2. Add the numbers together
3. Colour the answer!

Two player:
Each player chooses a colour. The winner is the one with the most pictures in their colour at the end.

Christmas Mixed Number Bonds to 10

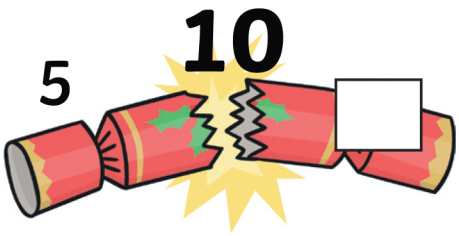

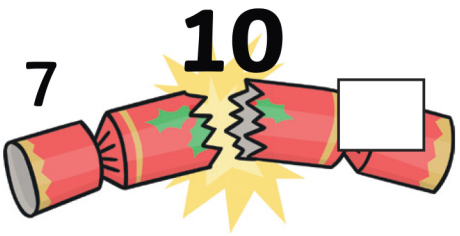

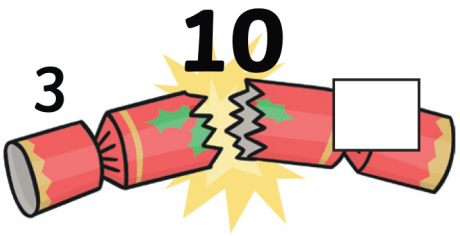

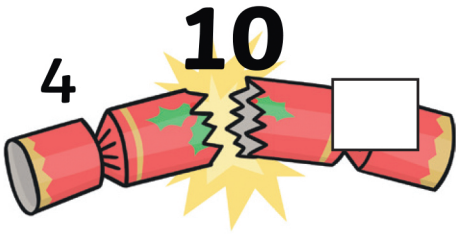

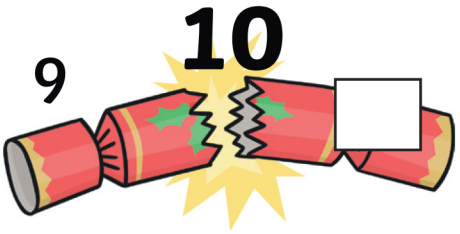

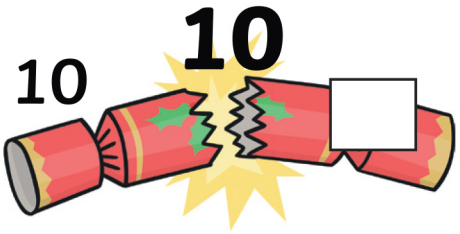

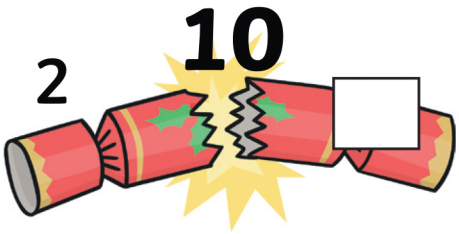

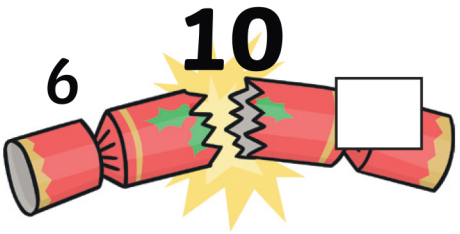

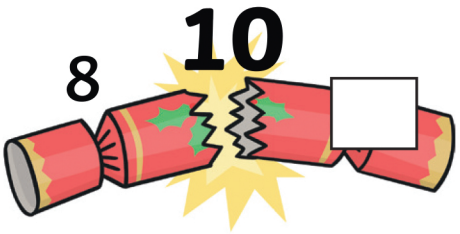

Find the number which adds to equal 10.
Write the missing number inside the cracker.

Christmas Addition and Subtraction Puzzle

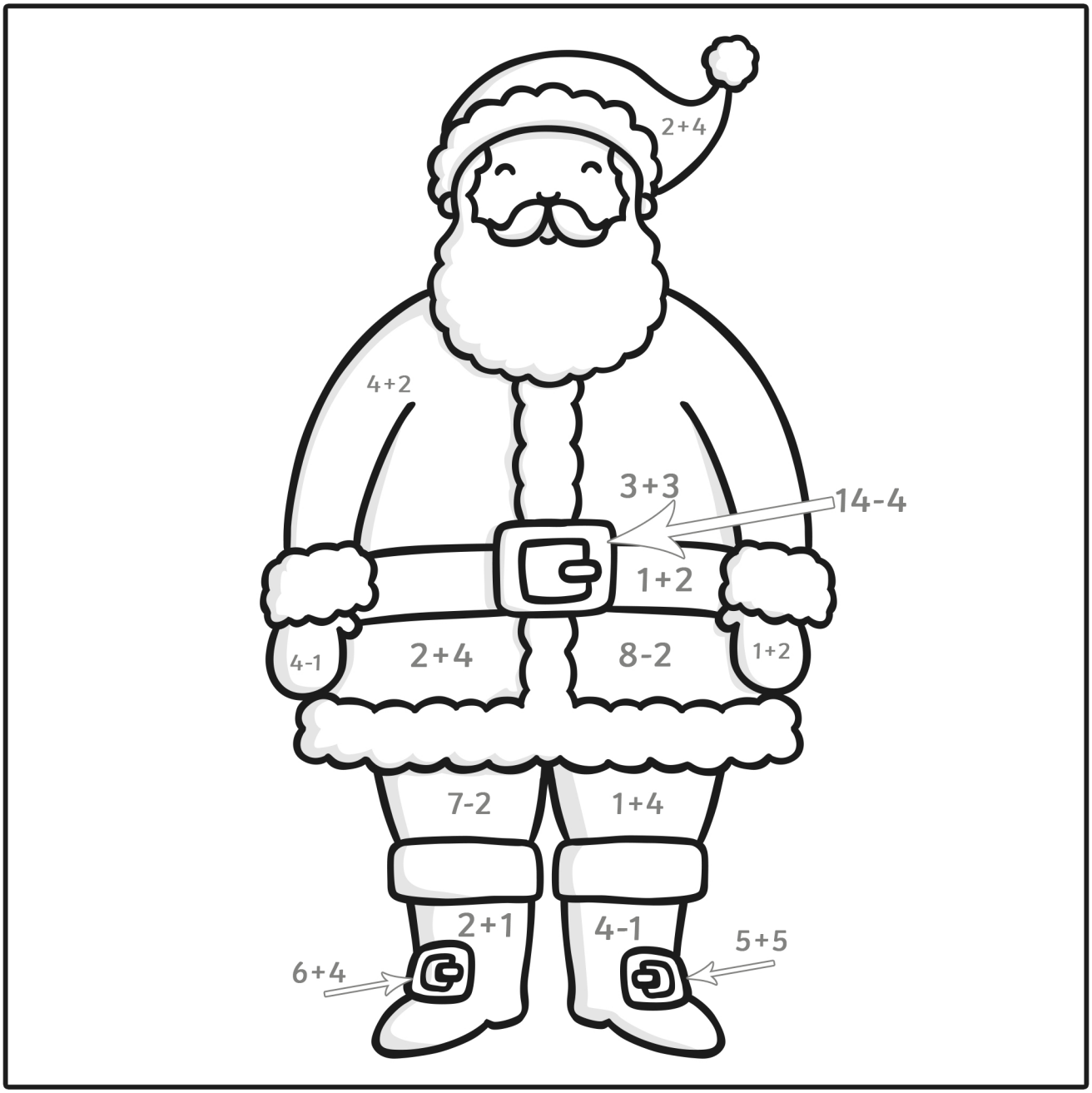

Work out the answers in the puzzle, then colour in the area using the colour guide below:

Yellow	Red	Brown	Black
10	6	5	3

Cut and paste the pictures to complete the pattern.

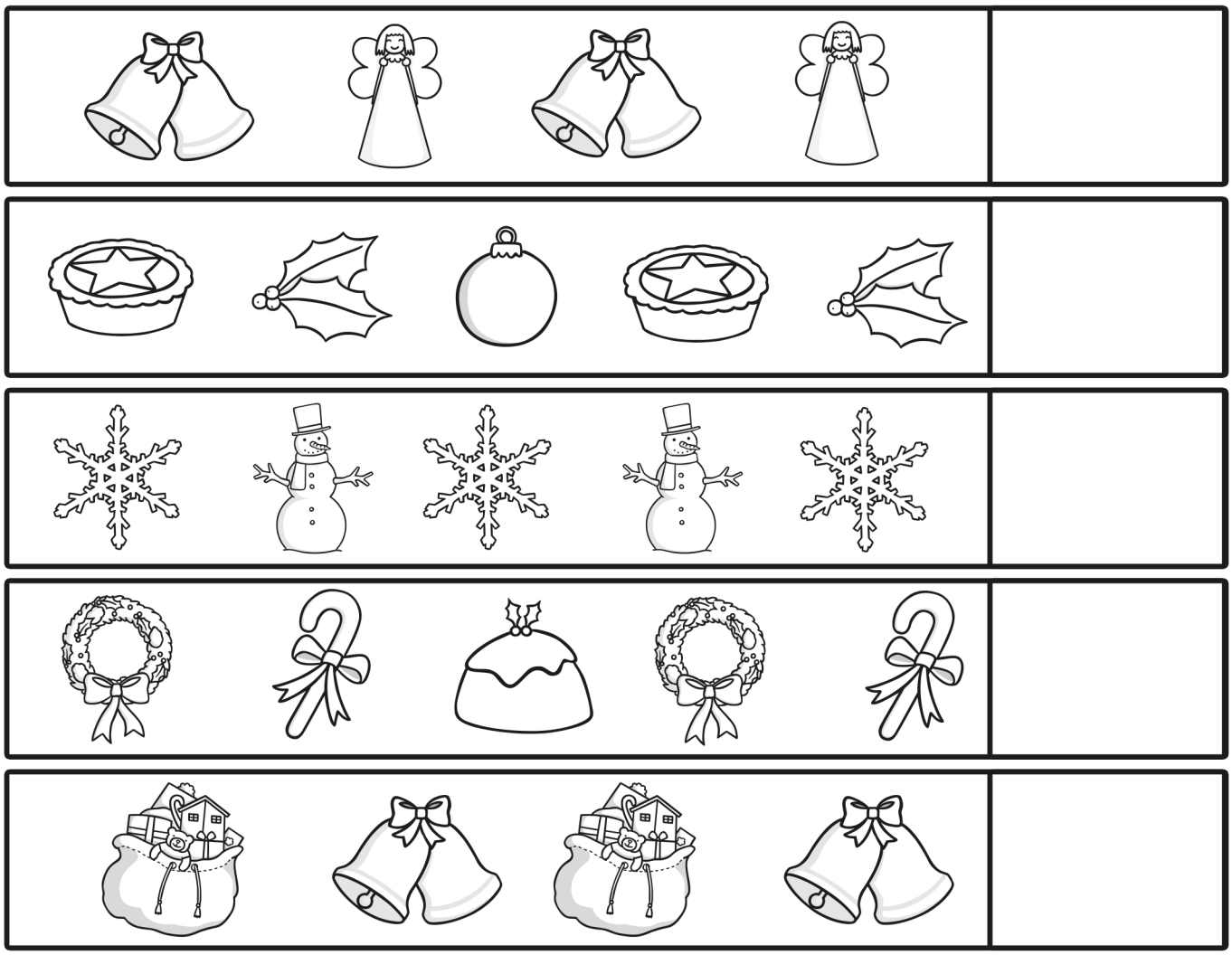

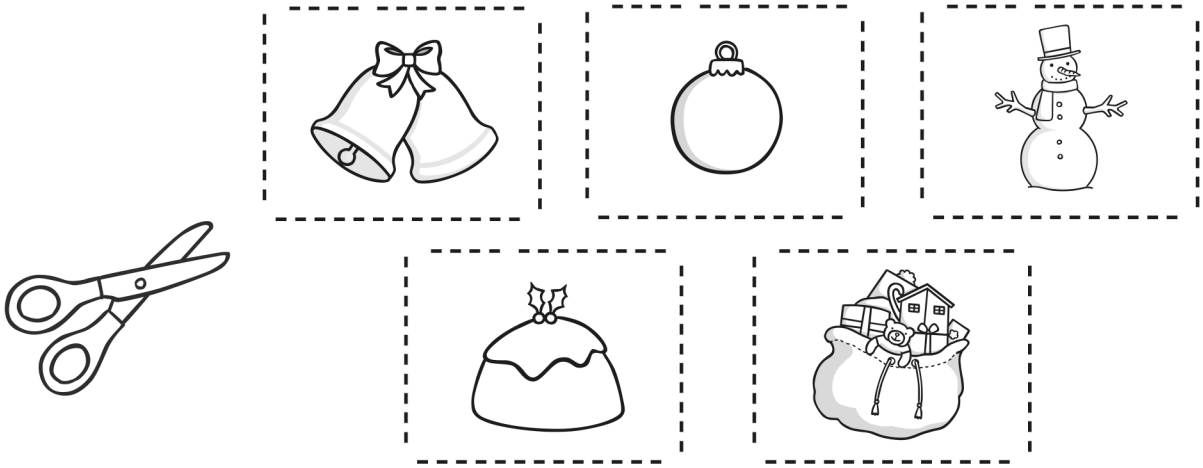

Cut and paste the number tiles in the correct order.

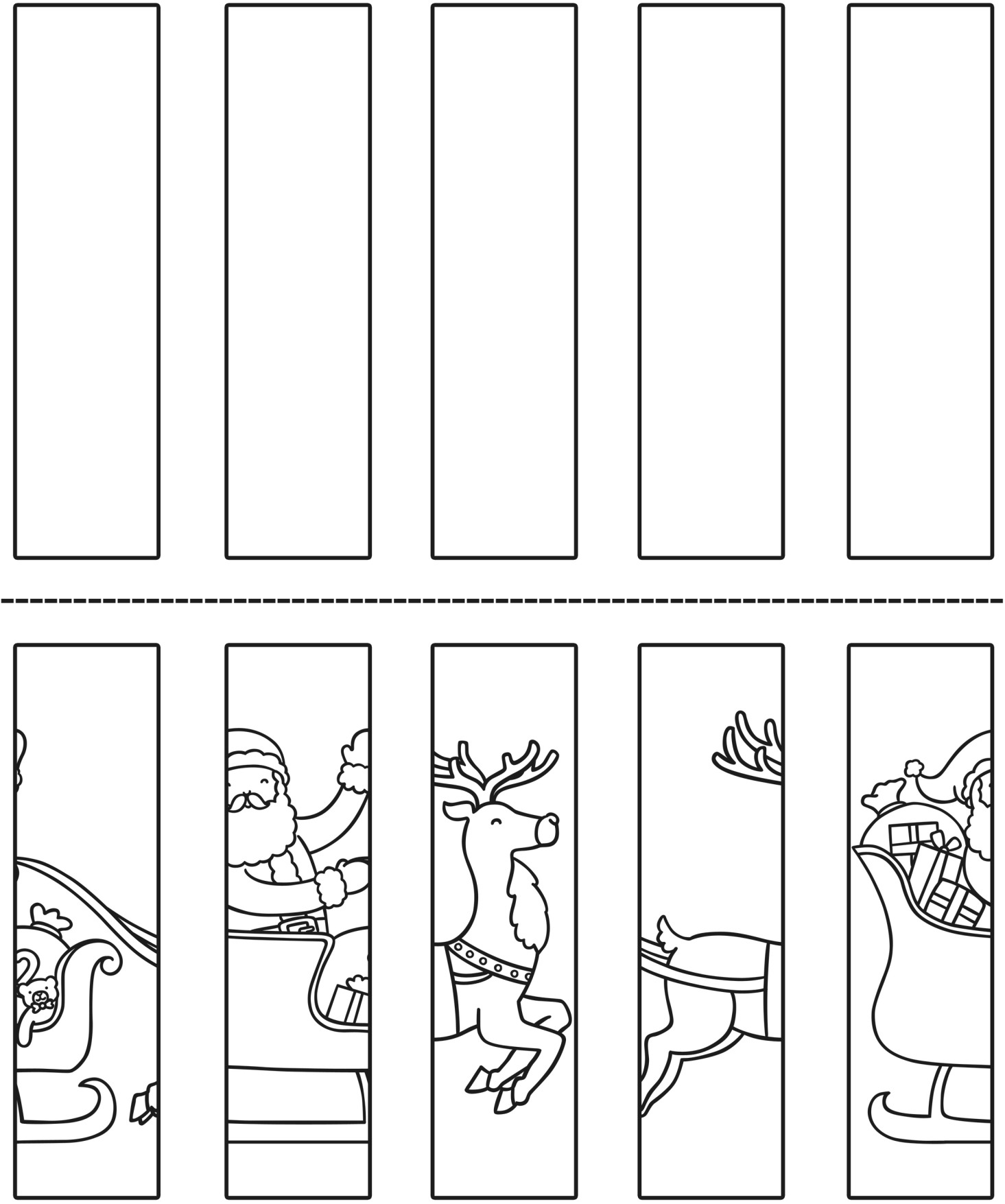

3 2 5 4 1

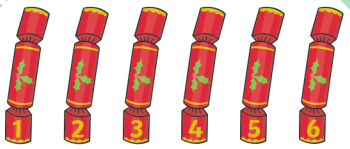

Which crackers do you need to pull to score:

a) 8 points
b) 7 points
c) 5 points?

Christmas Bauble Challenge

twinkl.co.uk

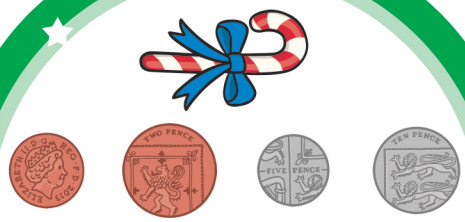

A candy cane costs less than 20p. How much could the candy cane cost if you paid with exactly 3 coins?

Christmas Bauble Challenge

twinkl.co.uk

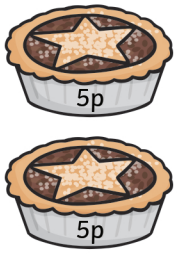

Which different coins could you use to pay for two mince pies?

Christmas Bauble Challenge

twinkl.co.uk

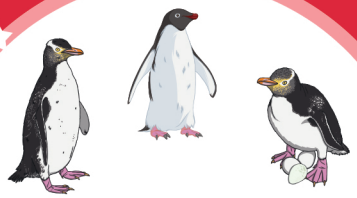

Three penguins laid 23 eggs in total. Each penguin laid an odd number of eggs. How many eggs did each penguin lay? Find all the different ways the penguins could have done this.

Christmas Bauble Challenge

twinkl.co.uk

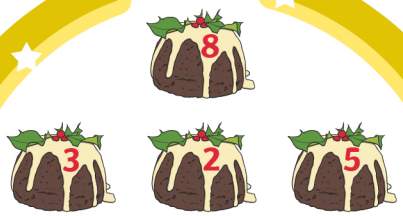

Pick a pair of puddings and add the 2 numbers together. Keep doing this to see how many answers you get. Now try it by taking away.

Christmas Bauble Challenge

twinkl.co.uk

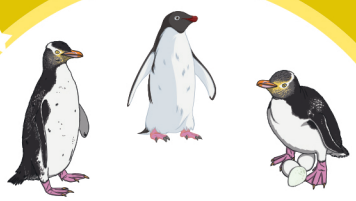

Three penguins laid 14 eggs in total. Each penguin laid an even number of eggs. How many eggs did each penguin lay? Find all the different ways the penguins could have done this.

Christmas Bauble Challenge

twinkl.co.uk

Cut and paste the missing numbers

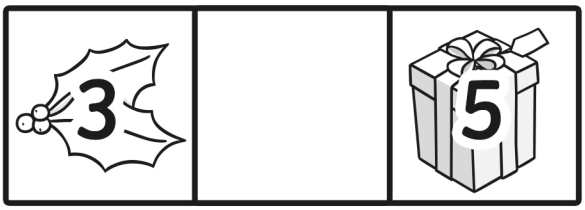

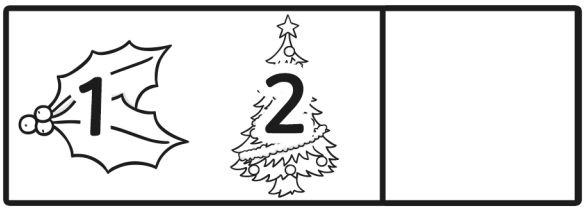

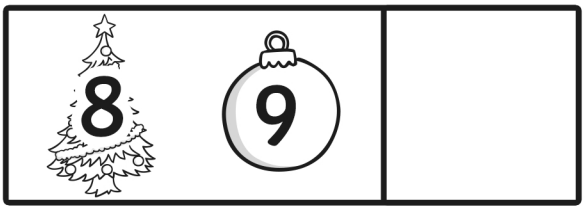

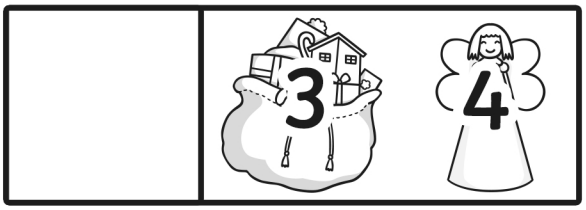

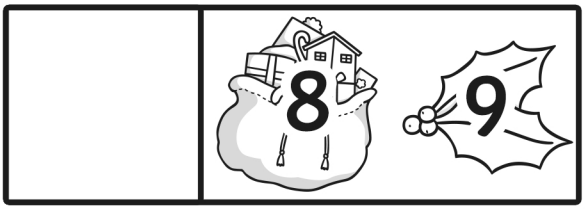

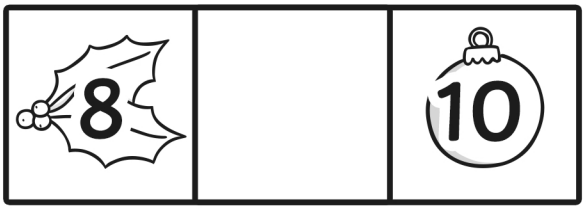

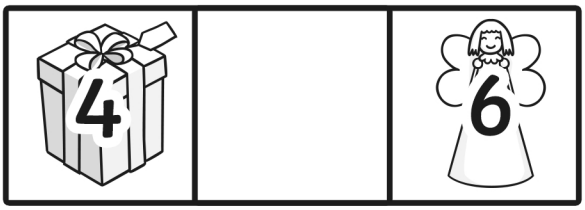

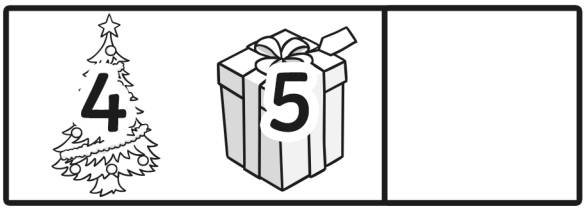

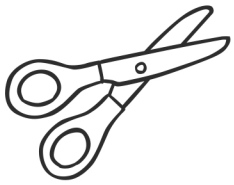

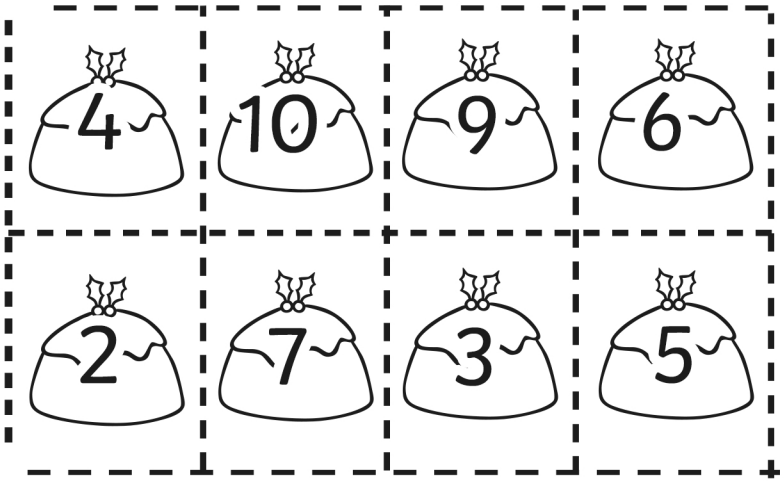

Christmas Block Graph

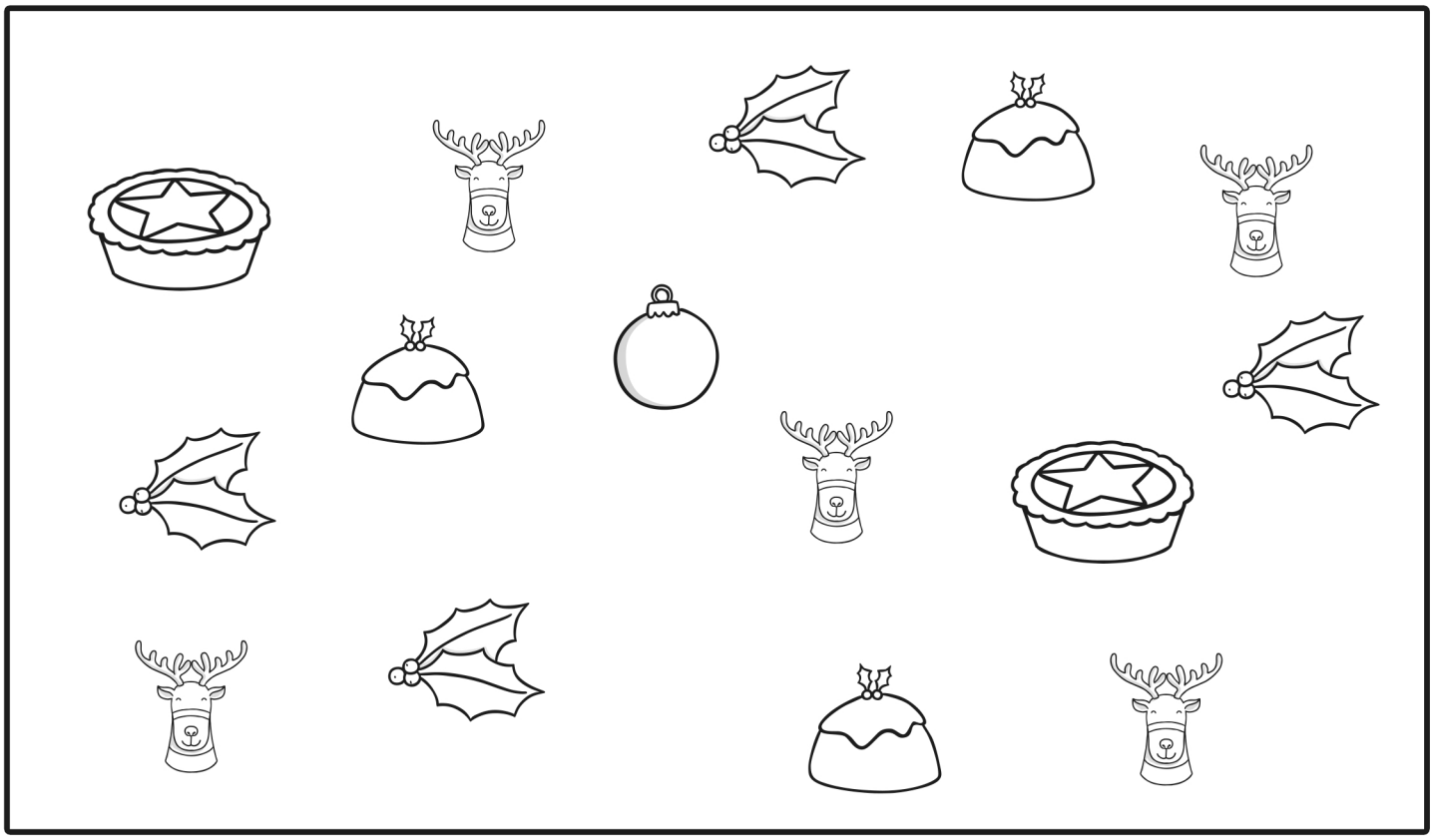

Colour a box for each item that you find.

5					
4					
3					
2					
1					
	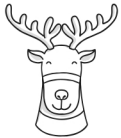	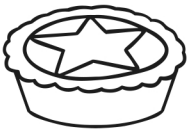	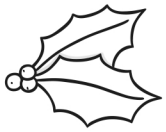	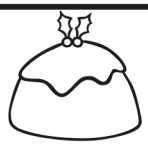	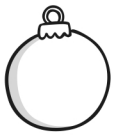

Christmas Dot-to-Dot

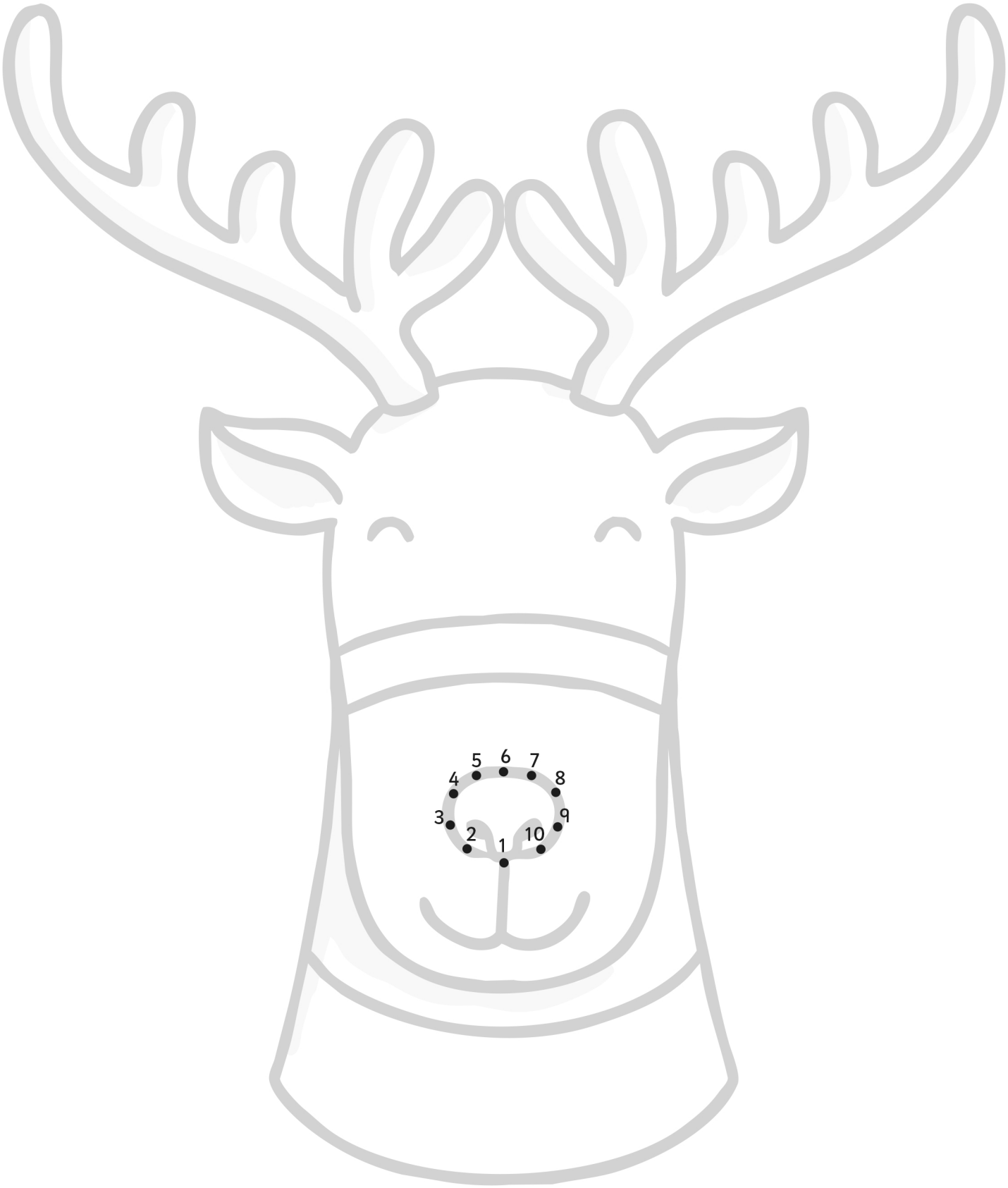

Christmas Missing Numbers 1-20

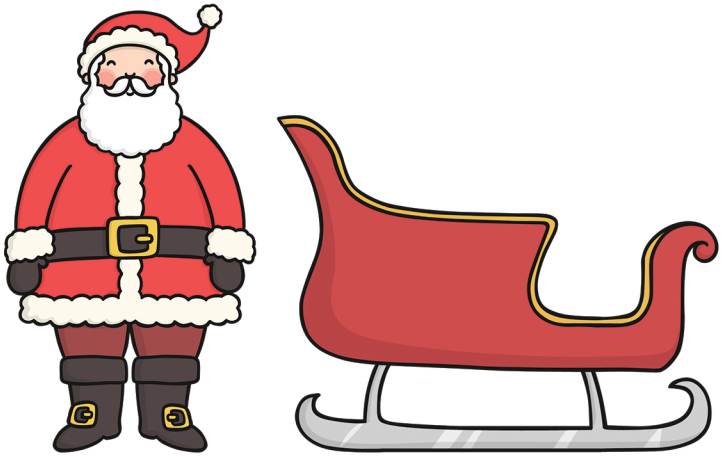

14 13 16 19 10 8 7 5 2 1

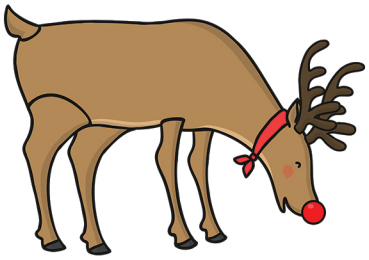